Vertex Form of the Parabola

Finding the Equation of a Parabola

Worksheet 2

Click on the link in the header or scan the QR-Code to View Online Notes and Tutorials.

For each of the parabola shown below:

1. Find the equation of the parabola in vertex form: $y = a\,(x - h)^2 + k$
2. Find the equation of the parabola in standard form: $y = a\,x^2 + bx + c$

Parabola 1

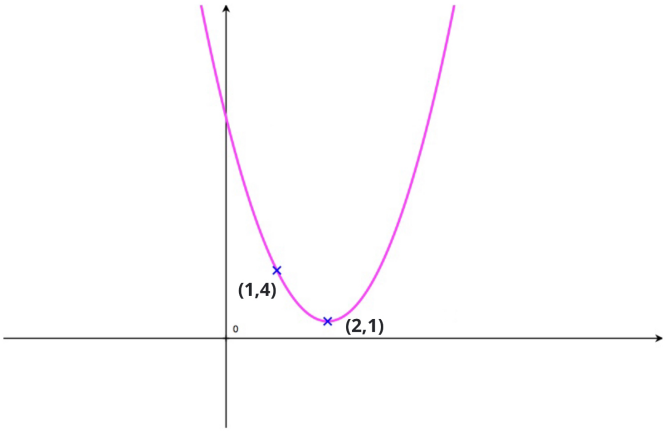

Parabola 2

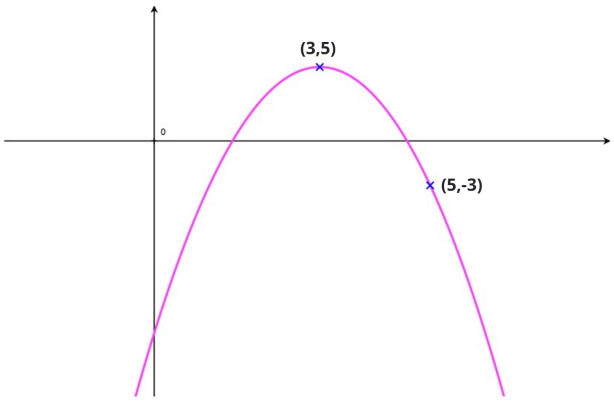

Parabola 3

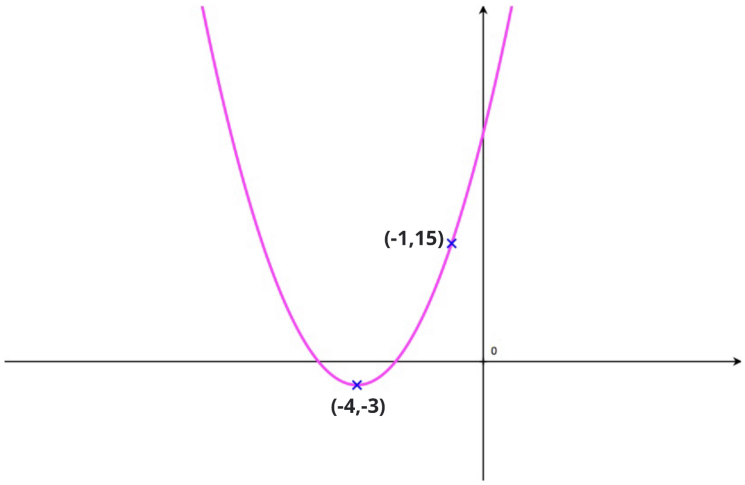

Parabola 4

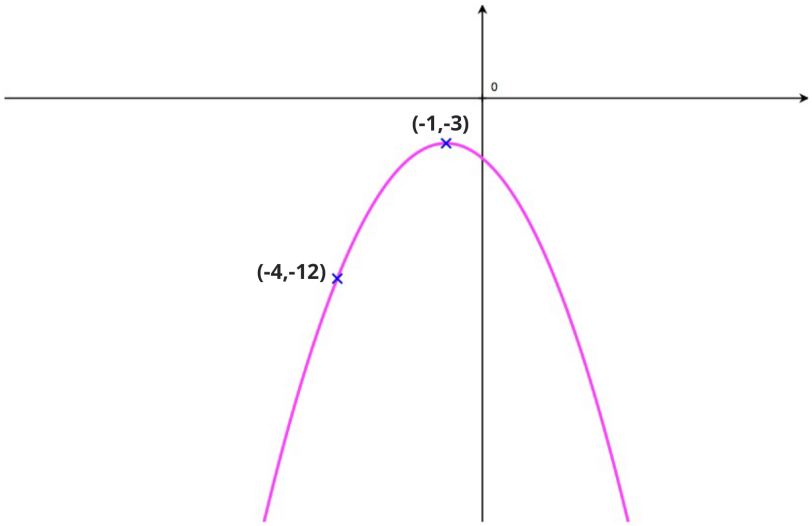

Parabola 5

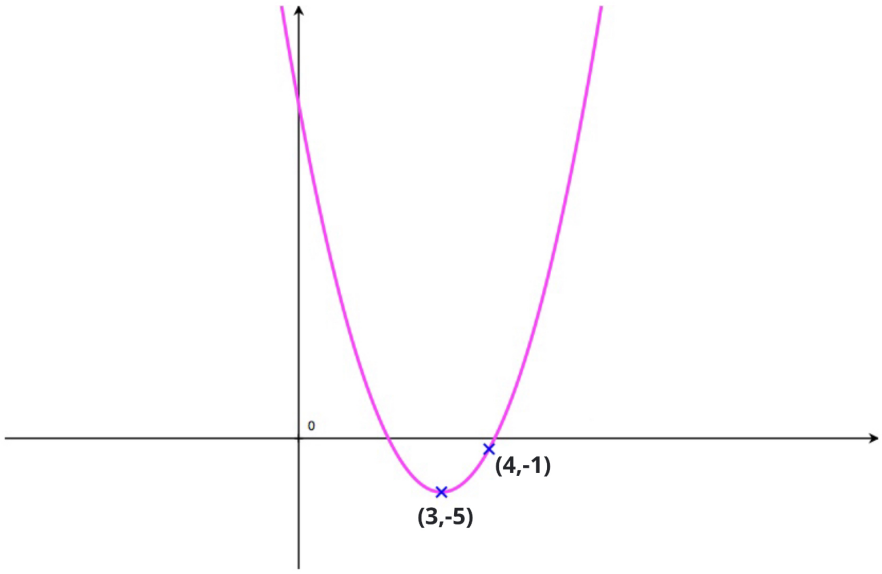